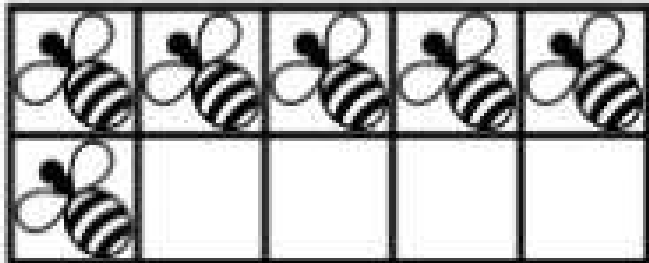


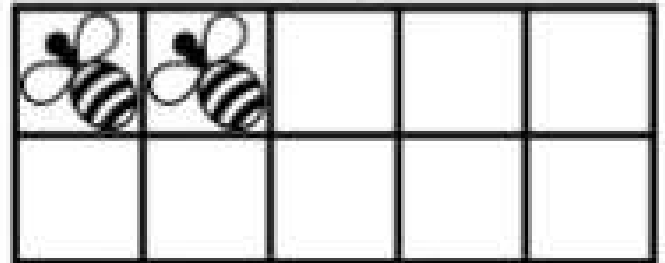
Addition with Ten Frames

Use the 10 frames to help you answer each question.


$$6 + \square = 10$$




$$2 + \square = 10$$



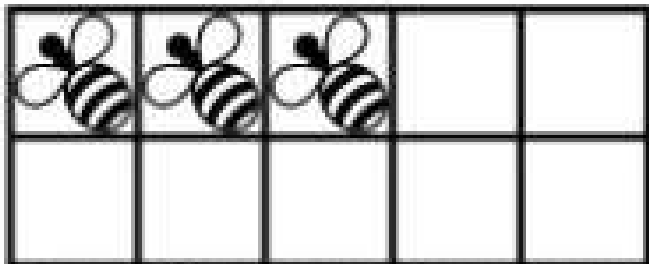
$$8 + \square = 10$$




$$1 + \square = 10$$




$$3 + \square = 10$$



$$4 + \square = 10$$



$$5 + \square = 10$$



$$7 + \square = 10$$

