Subtraction with Ten Frames

Use the 10 frames to help you answer each question.

10 - 1 = ☐

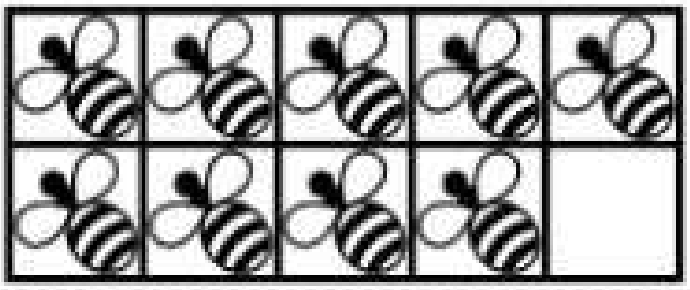

10 - 5 = ☐

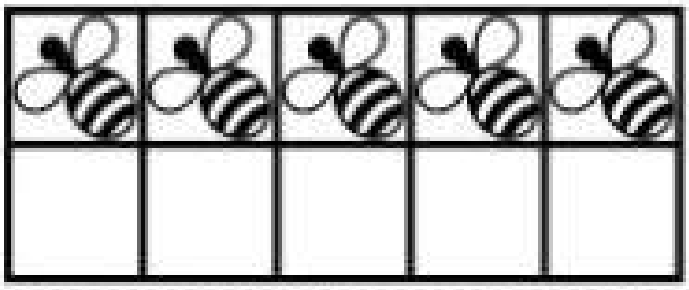

10 - ☐ = 2

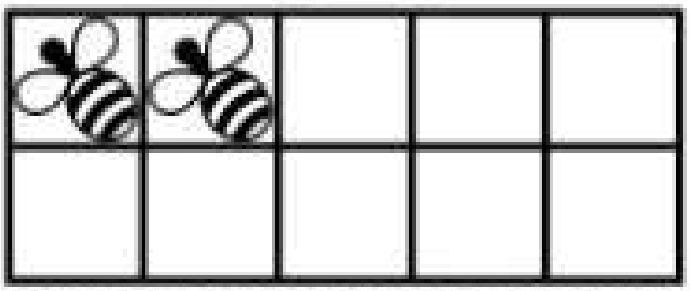

10 - ☐ = 6

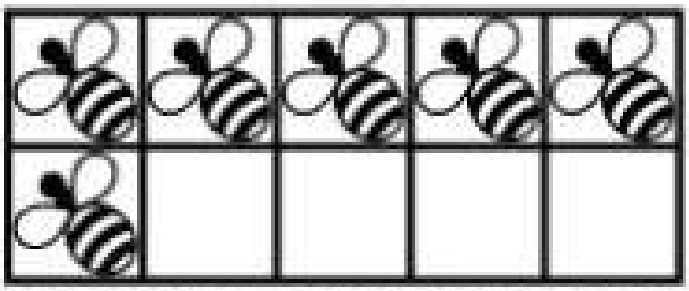

10 - 6 = ☐

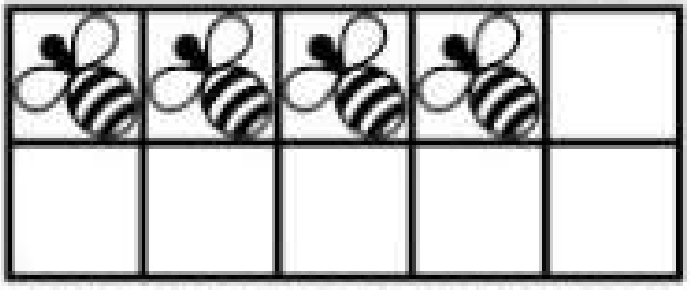

10 - 2 = ☐

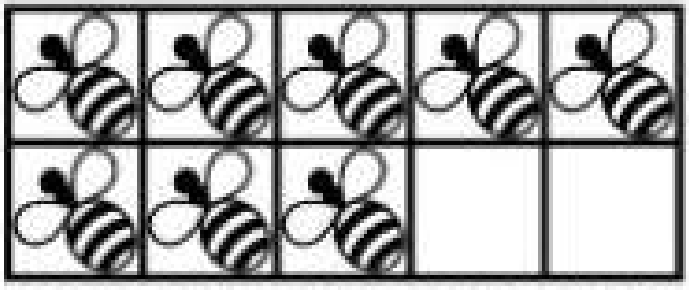

10 - ☐ = 7

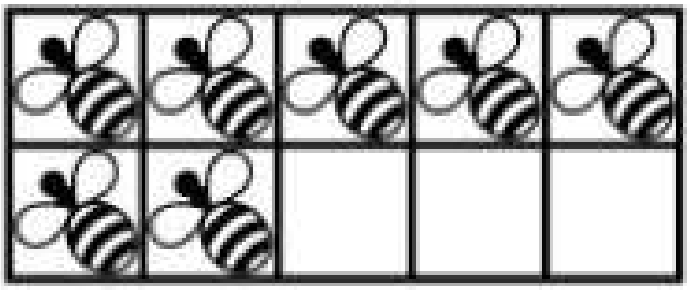

10 - ☐ = 3

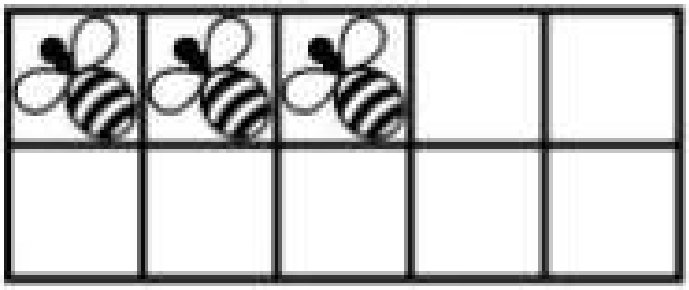